Name _____ Date _____

Base-Ten Place Value to 300

Write the number of hundreds, tens, and ones.

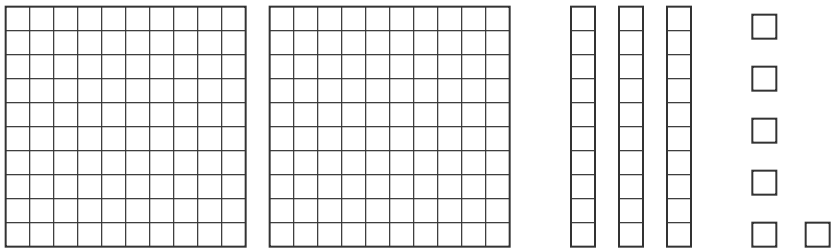

hundreds	tens	ones

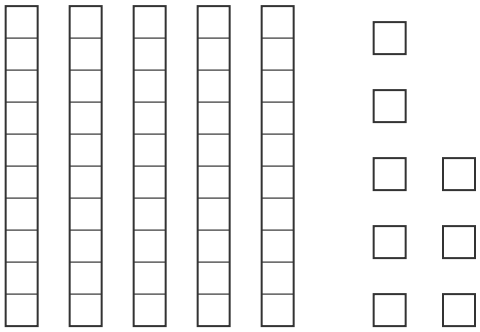

hundreds	tens	ones

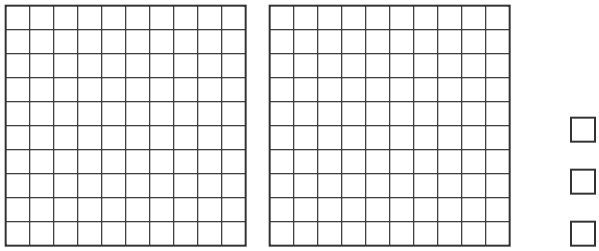

hundreds	tens	ones

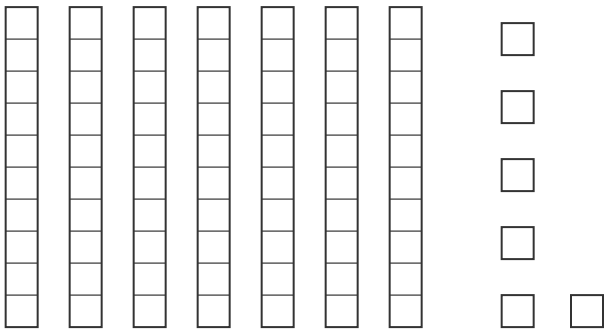

hundreds	tens	ones

ANIMAL MATH

Find worksheets, teacher tools, and more at animalmath.com

© 2026 Eggroll Games

Base-Ten Place Value to 300

Write the number of hundreds, tens, and ones.

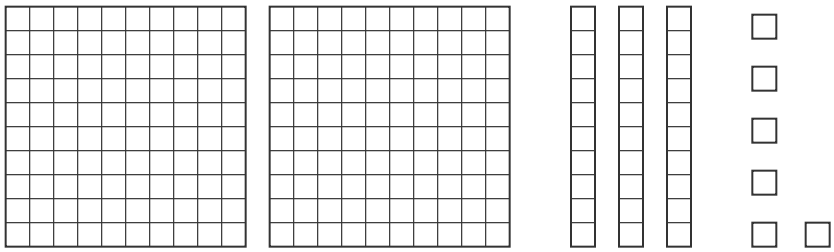

hundreds	tens	ones
2	3	6

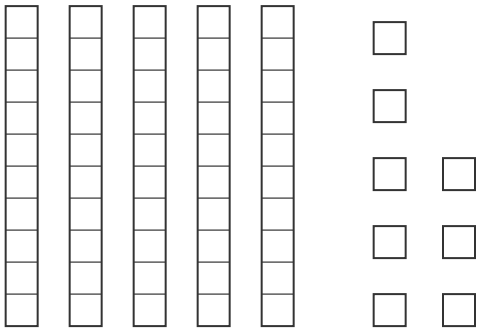

hundreds	tens	ones
0	5	8

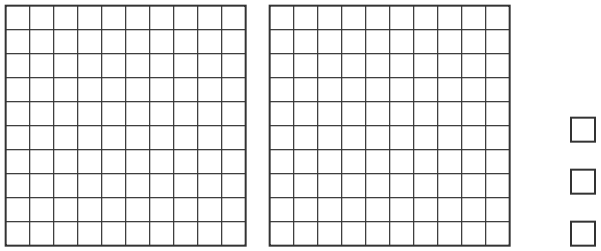

hundreds	tens	ones
2	0	3

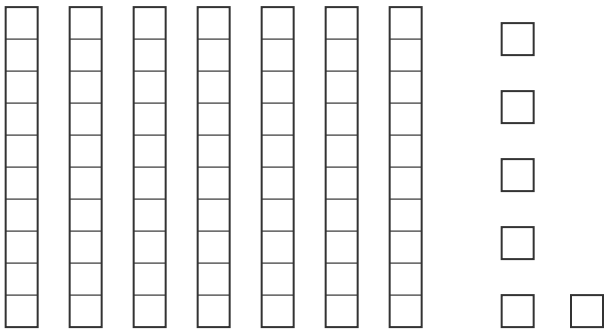

hundreds	tens	ones
0	7	6

© 2026 Eggroll Games