Name _____ Date _____

Comparing Groups

Read each problem and circle the correct answer.

Circle the group with more.

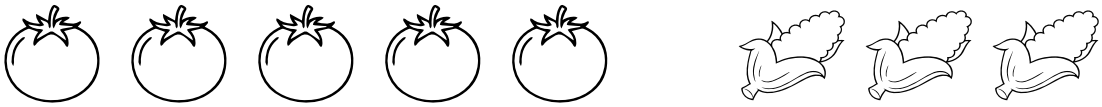

Circle the group with fewer.

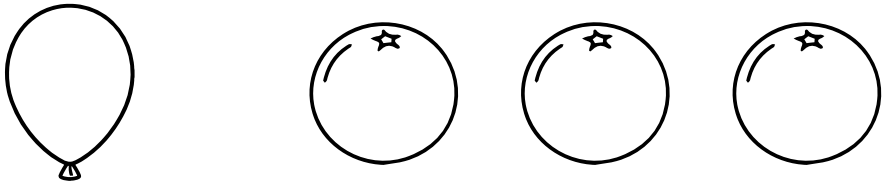

Circle the group with more.

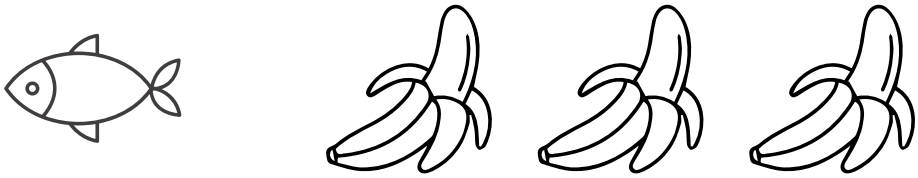

Circle the group with fewer.

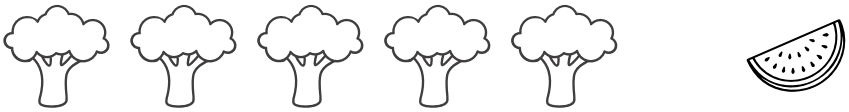

© 2026 Eggroll Games

Comparing Groups

Circle the group with more.

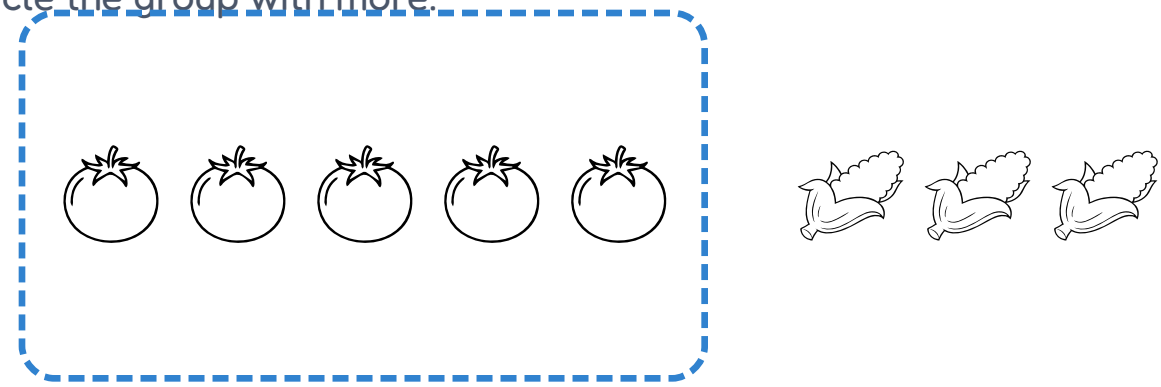

Circle the group with fewer.

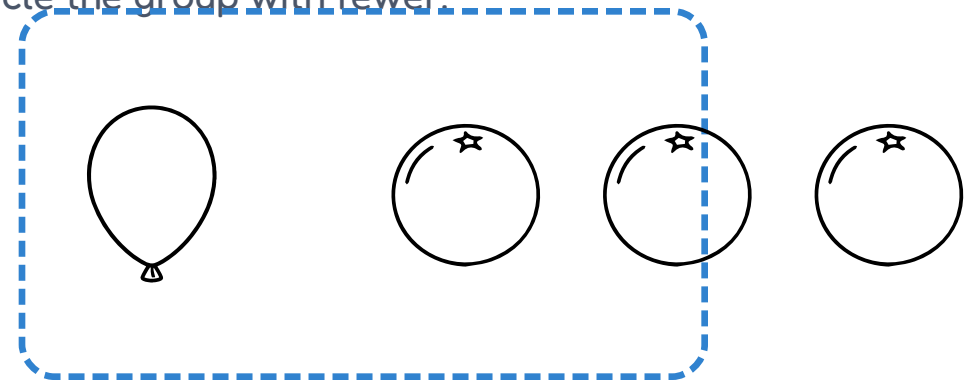

Circle the group with more.

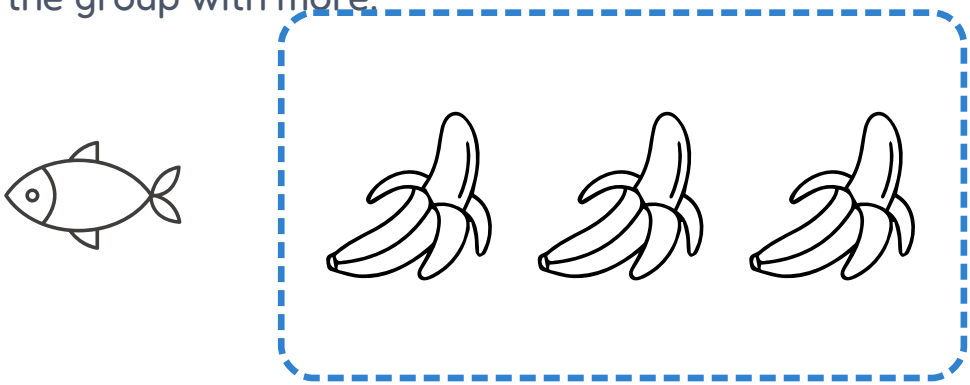

Circle the group with fewer.

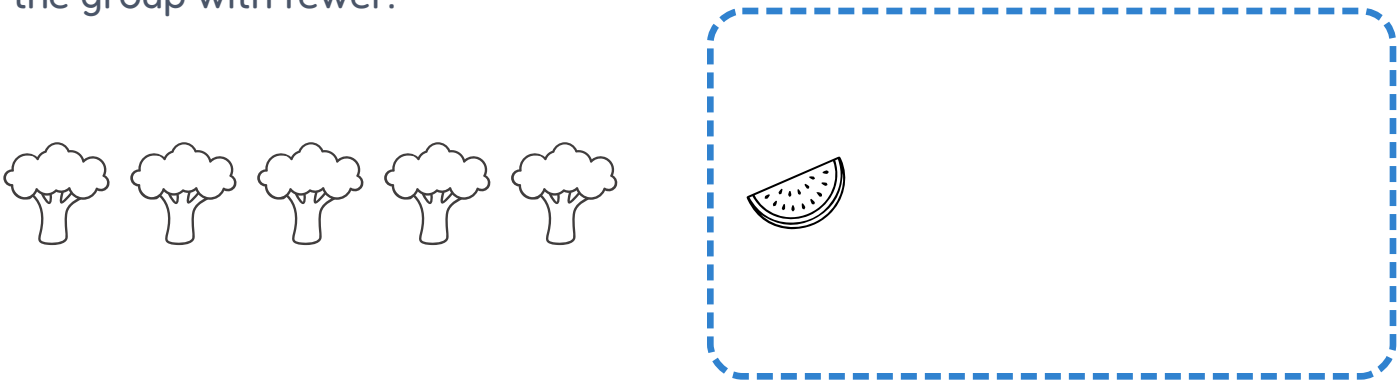

© 2026 Eggroll Games