Name _____ Date _____

Making 10

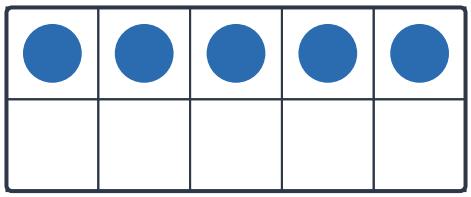

Find the missing number to make 10.

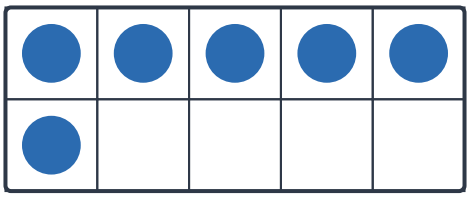

How many more to make 10?

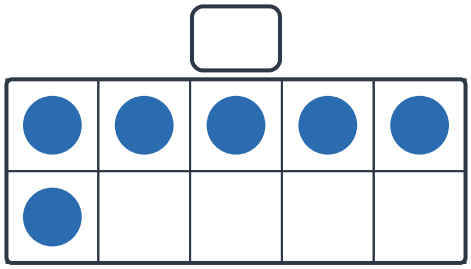

How many more to make 10?

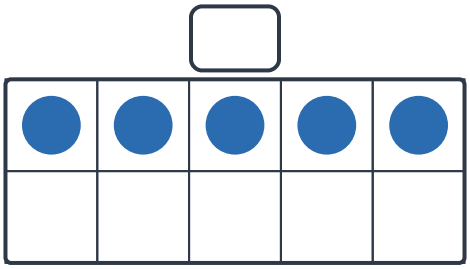

How many more to make 10?

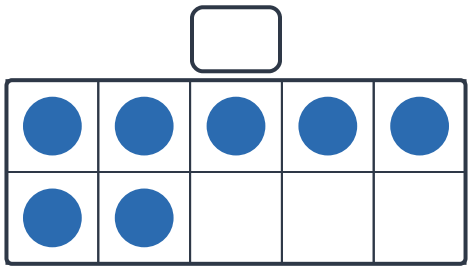

How many more to make 10?

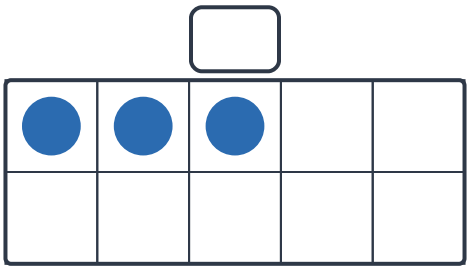

How many more to make 10?

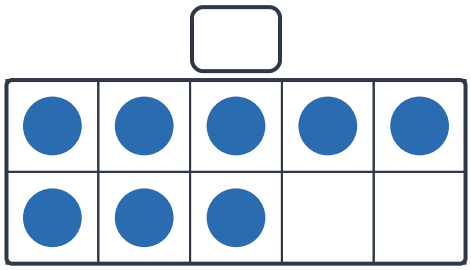

How many more to make 10?

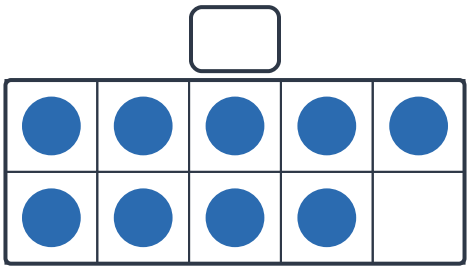

How many more to make 10?

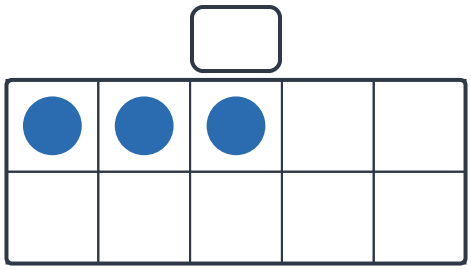

How many more to make 10?

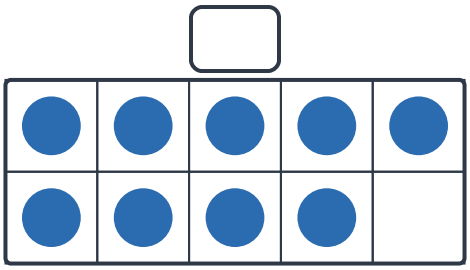

How many more to make 10?

How many more to make 10?

How many more to make 10?

© 2026 Eggroll Games

Making 10

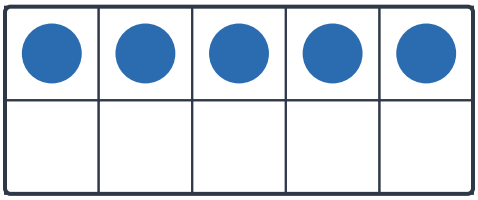

How many more to make 10?

5

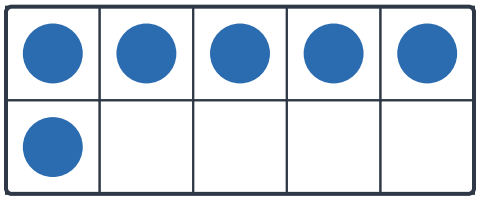

How many more to make 10?

4

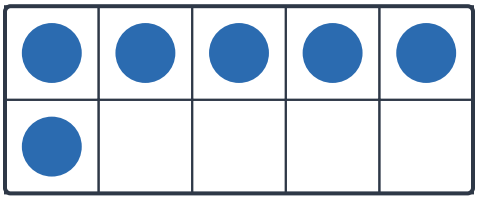

How many more to make 10?

4

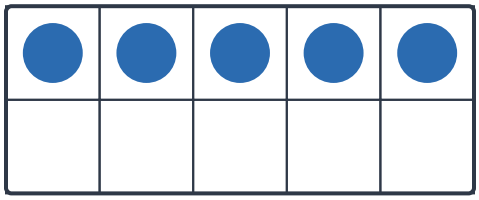

How many more to make 10?

5

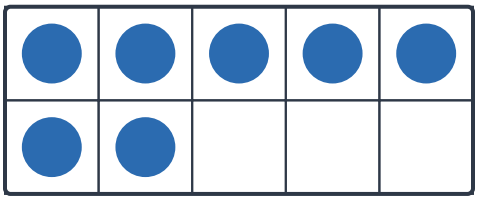

How many more to make 10?

3

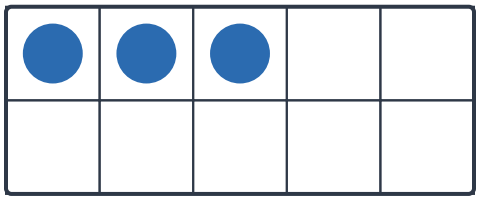

How many more to make 10?

7

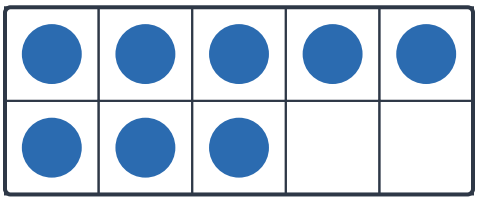

How many more to make 10?

2

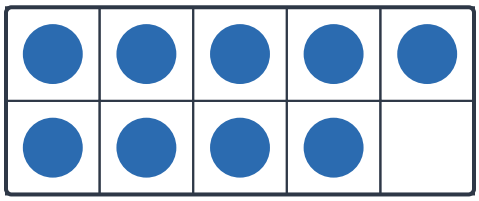

How many more to make 10?

1

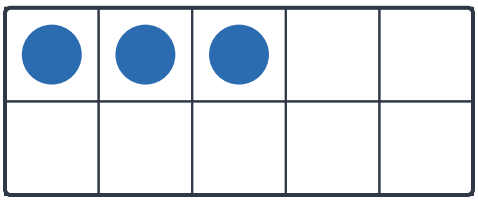

How many more to make 10?

7

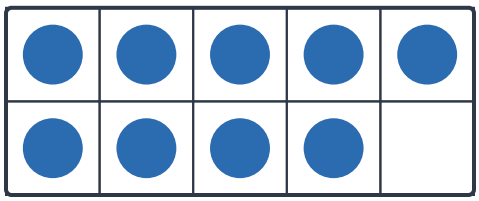

How many more to make 10?

1

© 2026 Eggroll Games