Name _____ Date _____

Subtract from 10

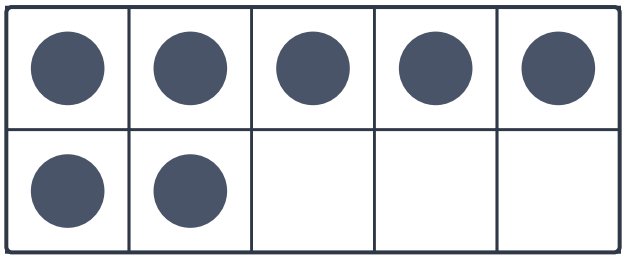

Find the missing number.

10 – ____ = 7

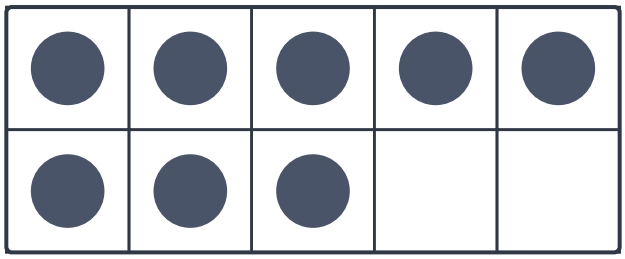

10 – 8 = ____

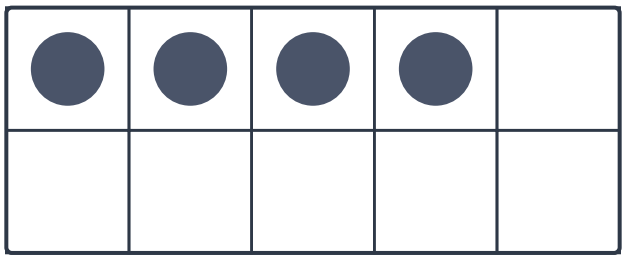

10 – ____ = 4

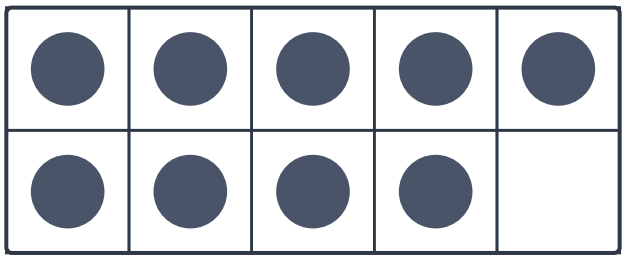

10 – ____ = 9

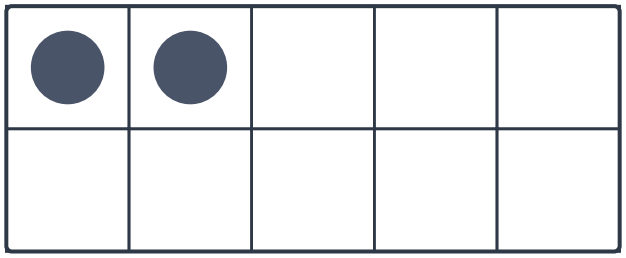

10 – 2 = ____

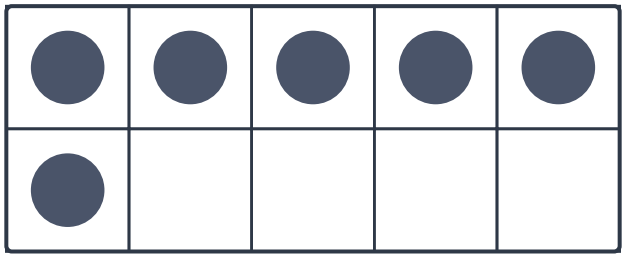

10 – ____ = 6

© 2026 Eggroll Games

Subtract from 10

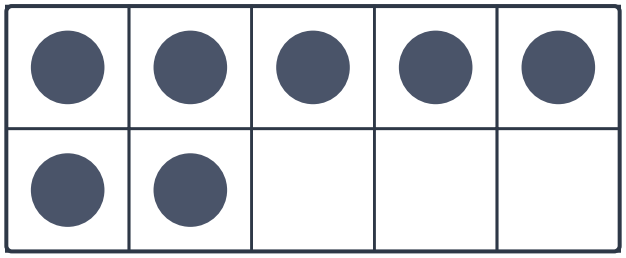

10 – 3 = 7

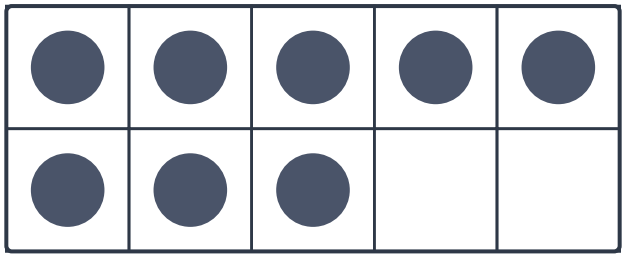

10 – 8 = 2

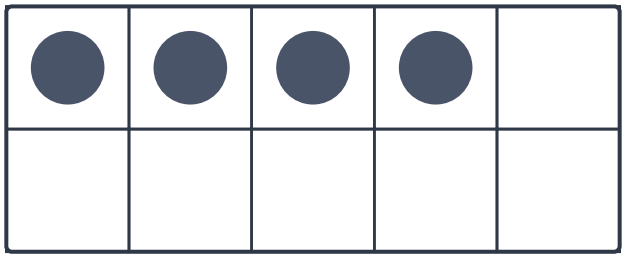

10 – 6 = 4

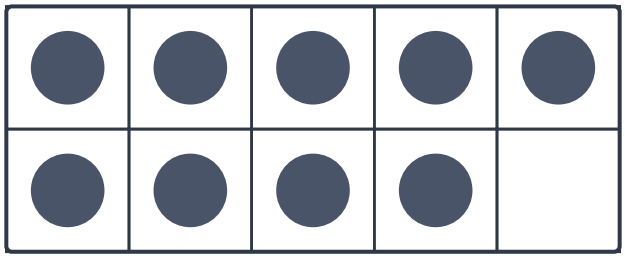

10 – 1 = 9

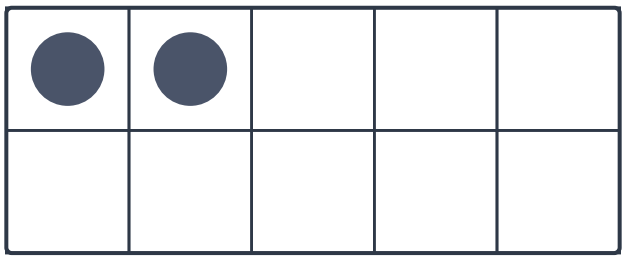

10 – 2 = 8

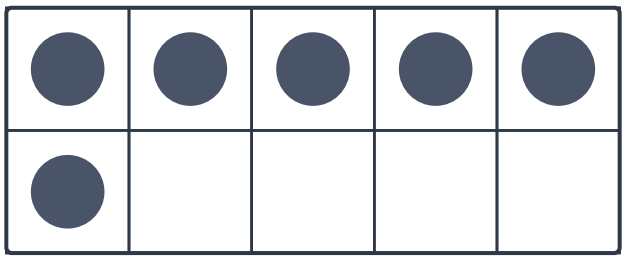

10 – 4 = 6

© 2026 Eggroll Games